买题库
maitiku.com 专业题库供应商

IBM

Exam C2140-189

Version

Version: 3.0

[Total Questions: 48]

http://www.maitiku.com QQ:860424807

Question No : 1

A BPM analyst is creating a process model for requesting a renovation permit. The BPM analyst is using the following description of the firstactivity:

"One of our municipal office clerks receives a paper permit application from the local resident, an applicant. The clerk first looks up the resident's name and address in our system, then enters the information from the paper application into the system, and assigns a temporary permit number to the application. When the application entry is complete, the clerk sends it to a manager to assign it to an adjudicator."

Which name should the BPM analyst use for the first task that accurately describes the activity and follows recommended naming conventions?

A. Application Entry
B. Create Application
C. Clerk Receive and Enter Application
D. Lookup name, create application, assign number, and send it to the manager

Answer: B

Question No : 2

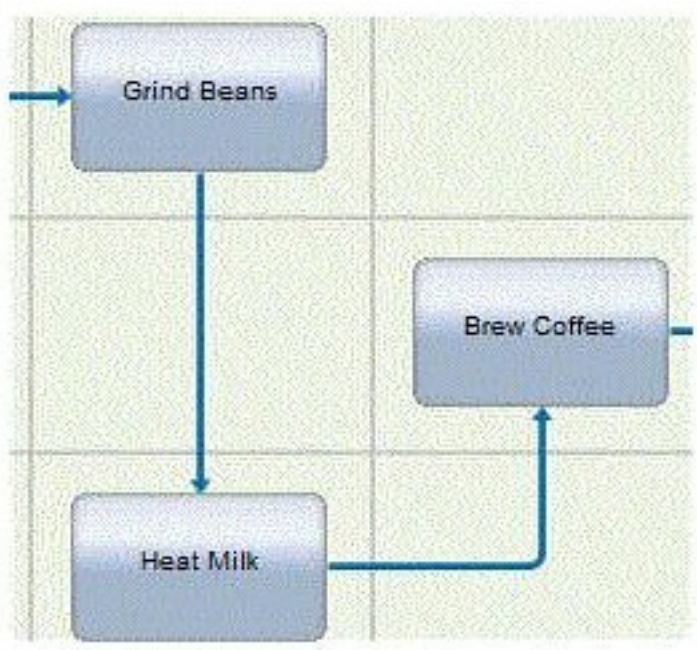

A BPM analyst needs to make a change to the connections in the following process diagram. The order of activities needs to be changed so that "Grind Beans" is followed by "Brew Coffee". "Heat Milk" will come last after "Brew Coffee".

http://www.maitiku.com QQ:860424807

How should the BPM analystmake this change to the connection?

A. Click on the "Brew Coffee" activity and drag it onto the connection between "Grind Beans" and "Heat Milk"
B. Click on the "Grind Beans" activity and drag it onto the connection between "Heat Milk" and "Brew Coffee"
C. Click on the connection between "Heat Milk" and "Brew Coffee" and drag the connection arrow to "Grind Beans"
D. Click on the connection between "Grind Beans" and "Heat Milk" and drag the connection arrow to "Brew Coffee".

Answer: A

Question No : 3

A BPM analyst is designing a process in the Process Diagram View, and realizes the process must account for a technical exception following an activity. What symbol in the BlueWorks Live needs to be used for this technical exception?

http://www.maitiku.com QQ:860424807

A.

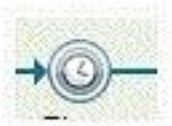

B.

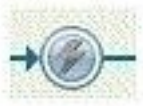

C.

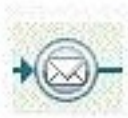

D.

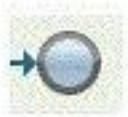

A. Option A
B. OptionB
C. Option C
D. Option D

Answer: B

Question No : 4

http://www.maitiku.com QQ:860424807

A BPM analyst has modeled the process for creating a custom coffee beverage. The BPM analyst noticed a lot of detail in the process model and has started refactoring the model to reduce the complexity.

Which section of the process represents a series of activities performed by the same participant that the analyst reduced into a single activity?

A.

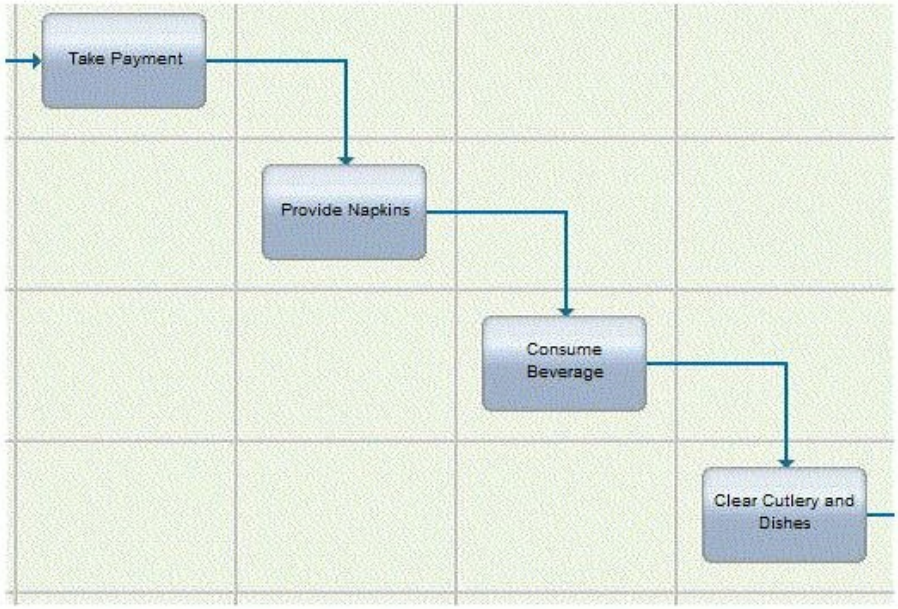

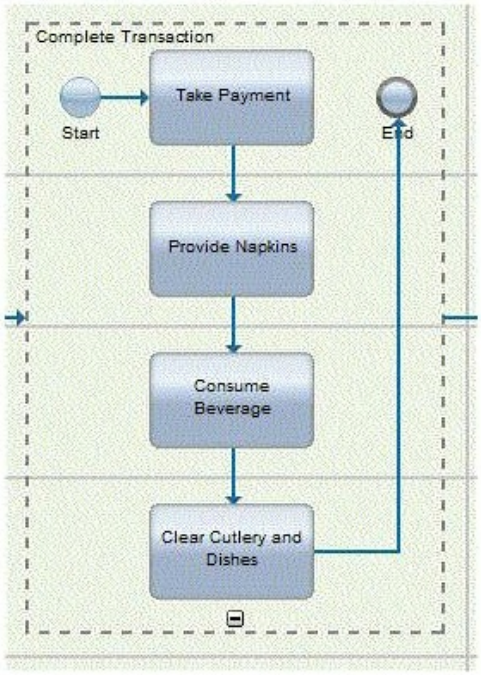

http://www.maitiku.com QQ:860424807

B.

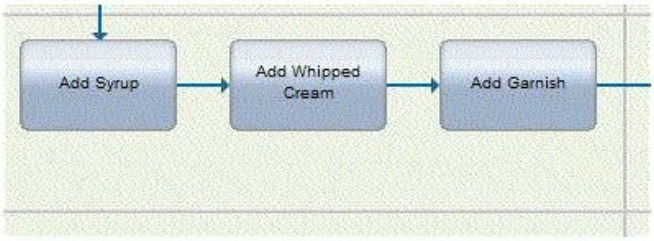

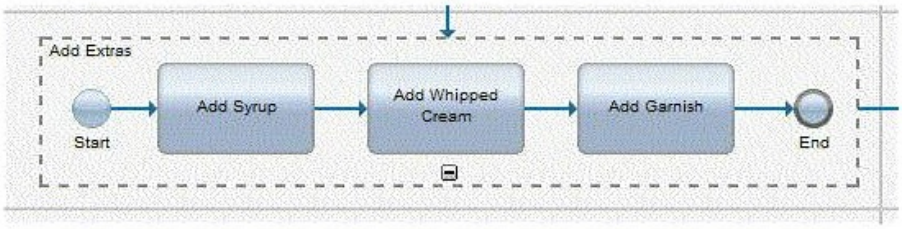

http://www.maitiku.com QQ:860424807

C.

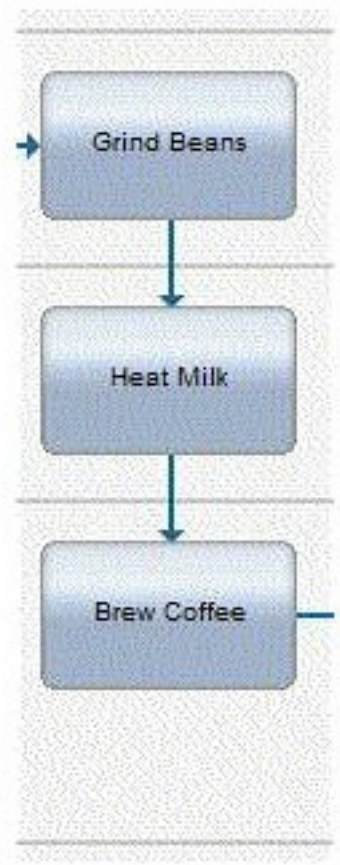

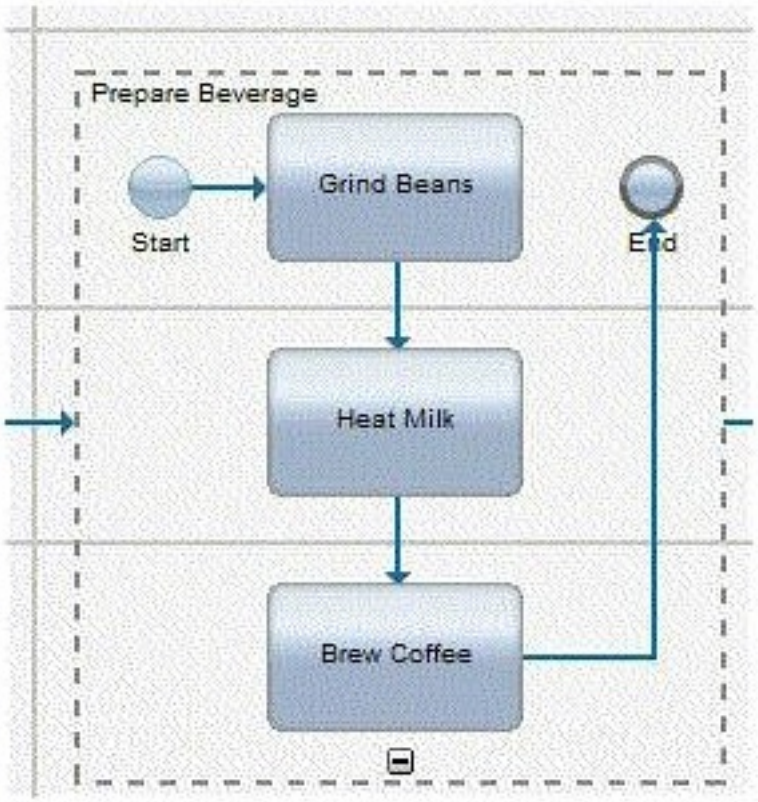

http://www.maitiku.com QQ:860424807